NOM _____ **DATE**_____**LECTURE**

Lis et écris l'heure indiquée par chaque pendule.

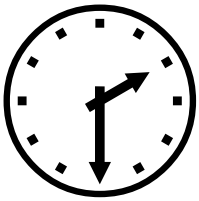

……. ……..……. ……..……..

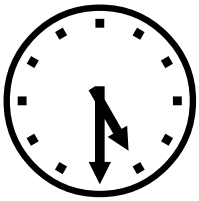

……. ……..……. ……..……..

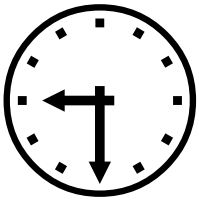

……. ……..……. ……..……..

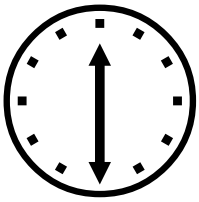

……. ……..……. ……..……..

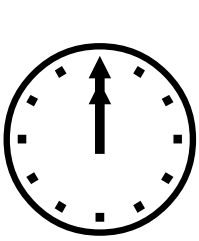

……

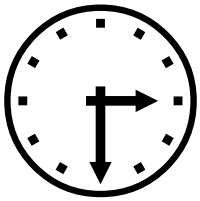

……..……. ……..……..

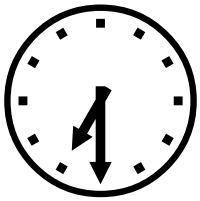

……..……. ……..……..

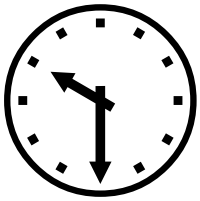

……..……. ……..……..

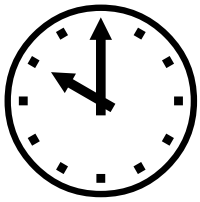

……..……. ……..……..

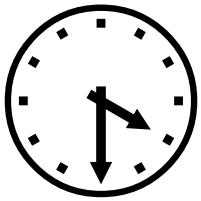

……..……. ……..……..

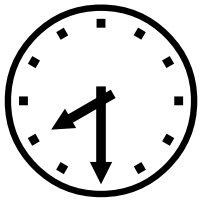

……..……. ……..……..

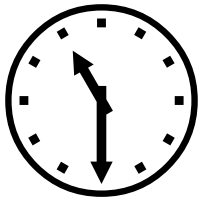

……..……. ……..……..

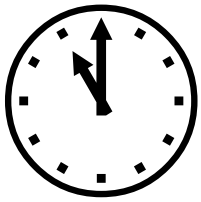

……..……. ……..……..