NOM …….. DATE …… MESURES DE MASSES

Compétence : comparer les objets pesés A VA NA

1 Entoure, quand c'est possible, l'objet le plus lourd.

a)

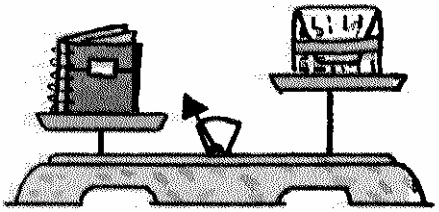

Le cahier ou la pochette de feutres ?

b)

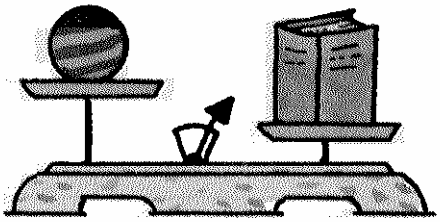

Le ballon ou le dictionnaire ?

c)

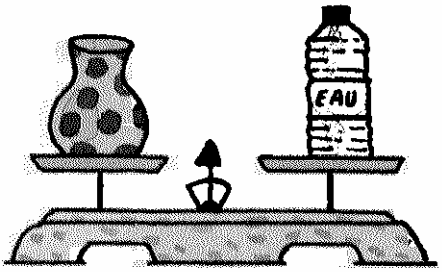

Le vase ou la bouteille d'eau ?

d)

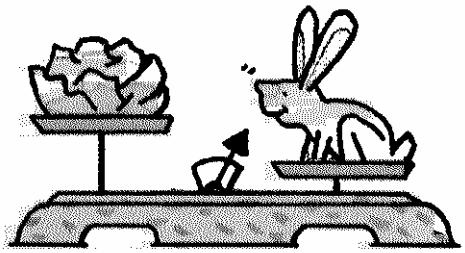

La salade ou le lapin ?

2

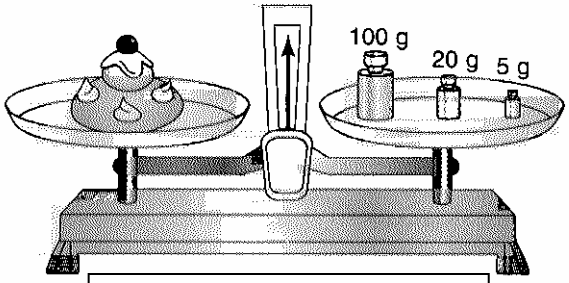

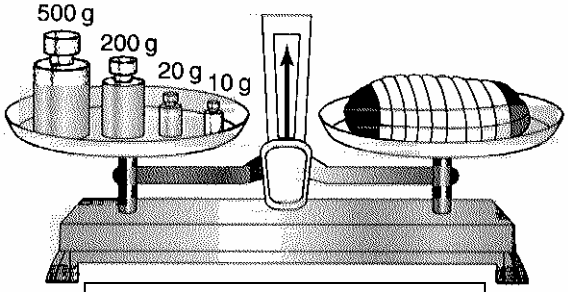

Calcule la masse du gâteau et celle du rôti.

…… ……

3

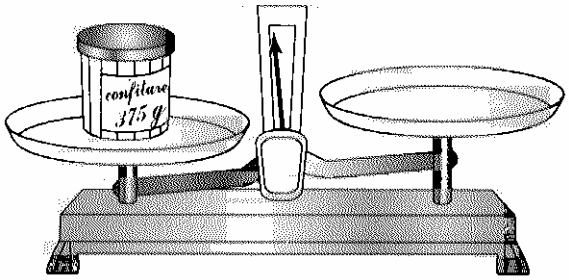

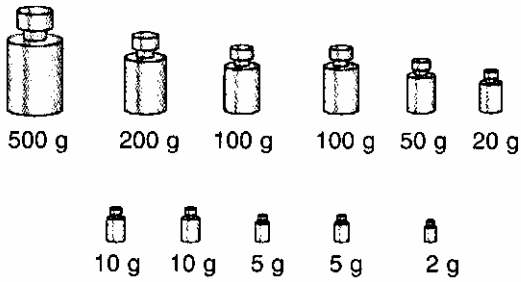

Ecris les masses dont tu as besoin pour équilibrer la balance.

……

NOM …….. DATE …… MESURES DE MASSES

Observe les dessins et écris le nom des objets du plus lourd au plus léger.

4 …….

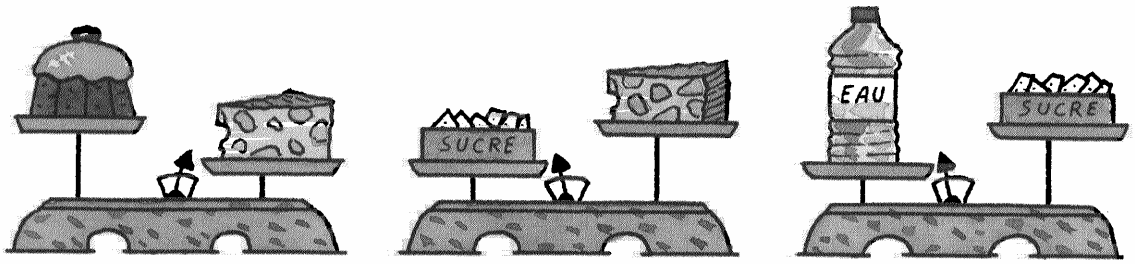

5

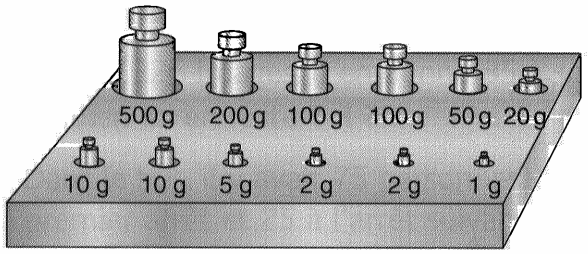

Combien pèse l'ensemble des masses de la boîte ?

……

6

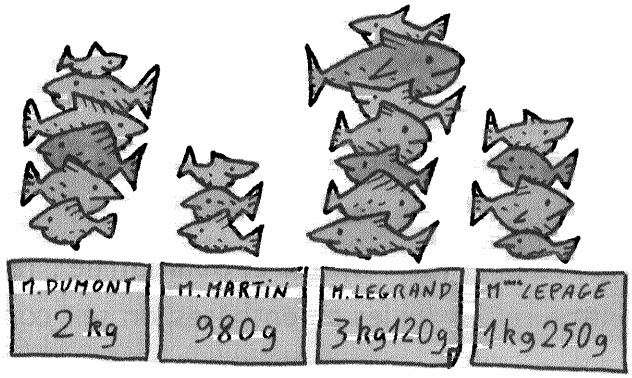

Voici le classement d'un concours de pêche. Classe les pêcheurs.

1er …….. 2ème …….

3ème …… 4ème …….

7 a) Dans le tableau, on a écrit les masses utilisées pour peser trois objets.

	1 kg	500 g	200 g	100 g	50 g	20 g	10 g	5 g	2 g	1 g
livre		1		1	1	2		1	3	
salade			2	1	1	2				
oeuf					1		1	1	2	

Complète :

Le livre pèse : …… La salade pèse : ……..

L'œuf pèse : …….

b) Complète le tableau suivant pour obtenir les masses indiquées.

	1 kg	500 g	200 g	100 g	50 g	20 g	10 g	5 g	2 g	1 g
730 g										
127 g										
478 g										